1. How many centimeters long are these things?

(a)

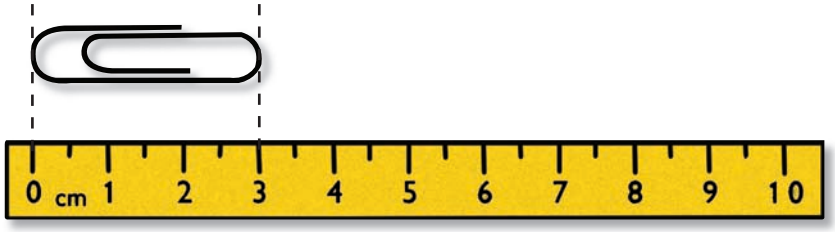

The paper clip is ____ cm long.

(b)

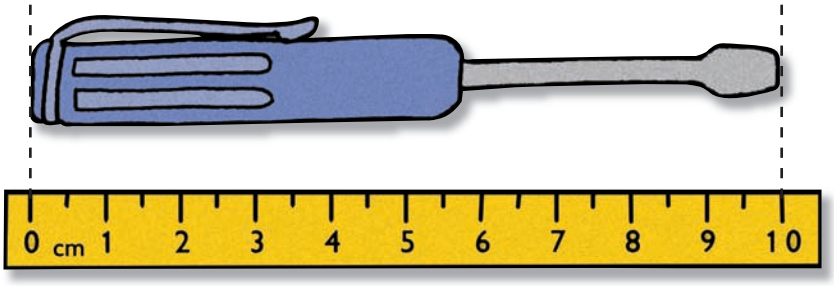

The screwdriver is ____ cm long.

2.

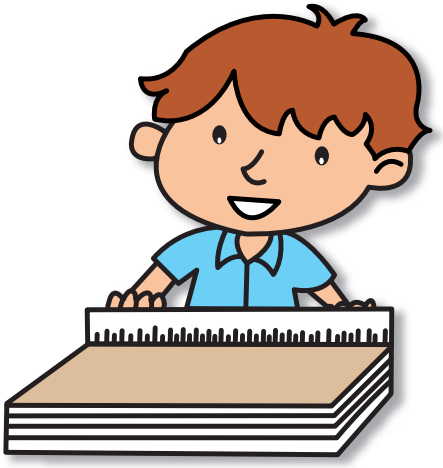

Use your ruler to measure the length and width of your textbook.

The length is about ____ cm.

The width is about ____ cm.